NAME:

DATE:

ACTIVITY 1

Counting by 10's

A. Fill in the blanks with the missing number.

1 . 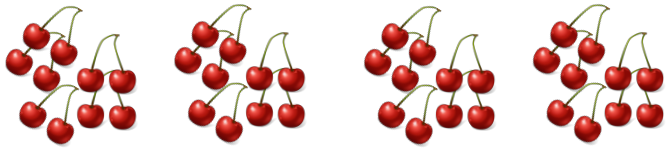

10 ___ 30 40 Ans : ___

2. 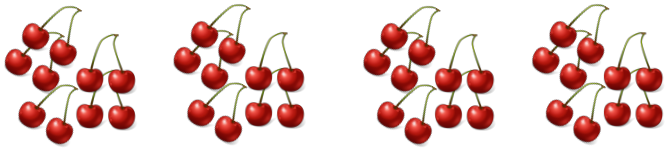

50 60 70 ___ Ans: ___

3. 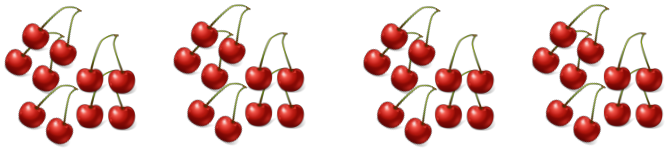

90 100 ___ 110 Ans: ___

4. 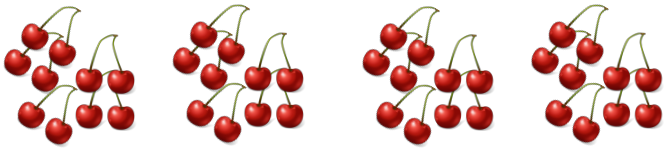

120 130 ___ 150 Ans: ___

5. 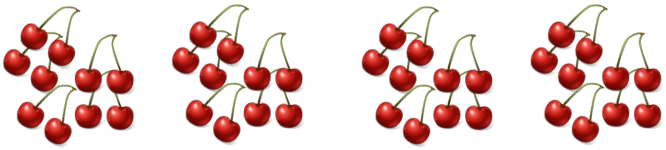

160 ___ 180 190 Ans: ___

By : Jun Callueng- EDCHAT.COM

THIS WORKSHEET MAY BE PHOTOCOPIED FOR CLASSROOM USE © 2020 THE EDCHAT NETWORK

NAME:

DATE:

A. Fill in the blanks with the missing number.

1 . 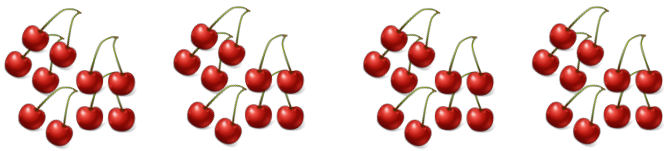

10 __ 30 40 Ans : 20

2. 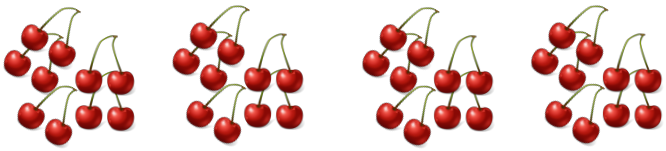

50 60 70 __ Ans: 80

3. 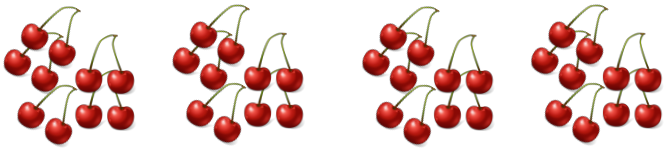

90 100 __ 110 Ans: 120

4. 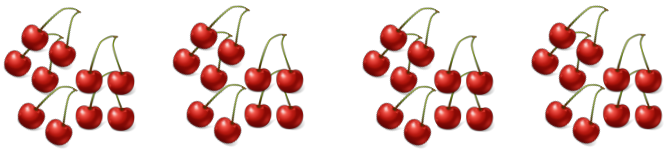

120 130 __ 150 Ans: 140

5. 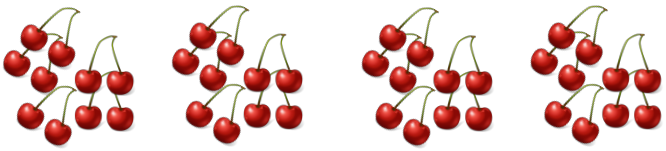

160 __ 180 190 Ans: 170

By : Jun Callueng- EDCHAT.COM

THIS WORKSHEET MAY BE PHOTOCOPIED FOR CLASSROOM USE © 2020 THE EDCHAT NETWORK